Name _____

Reteaching
13-4

Different Shapes with the Same Perimeter

Different shapes can have the same perimeter.

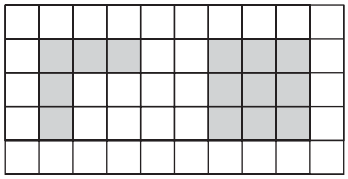

These shapes have the same perimeter.

Both of these shapes have perimeters of 12 units.

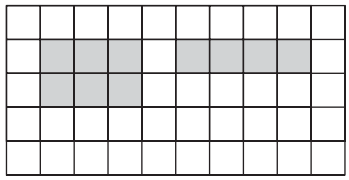

Rectangles with different shapes can also have the same perimeter.

Both of these rectangles have perimeters of 10 units.

Draw a figure with each perimeter.

1.

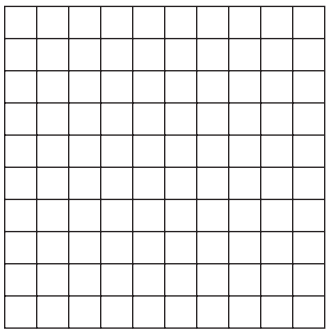

8 units

2.

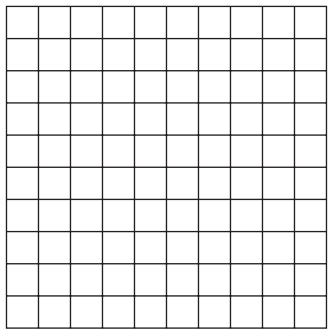

12 units

3.

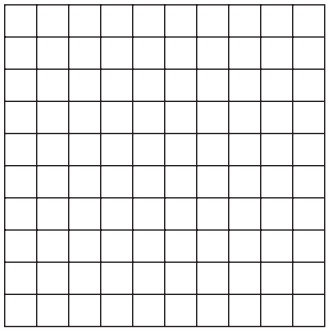

10 units

4.

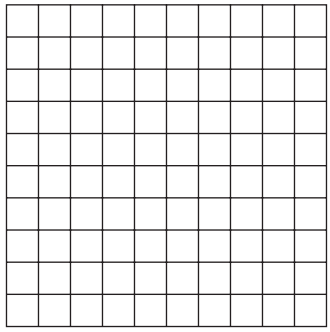

14 units

5. Name the lengths of the sides of three rectangles that have perimeters of 14 units. Use only whole numbers.

_____

Copyright © Pearson Education, Inc., or its affiliates. All Rights Reserved.